# CSAP Grade 5
# Mathematics

**1** Choose the letter that has **more** than one line of symmetry.

| A | P | E | H |
|---|---|---|---|
| ○ | ○ | ○ | ● |

© Colorado Department of Education
Page may be reproduced electronically.

**2** The number 36 is a square number. On the grid below, draw a figure that shows 36 as a square number.

grid—pattern of lines that form squares



© Colorado Department of Education
Page may be reproduced electronically.

**Rubric**

**Exemplary Response:**

2 Points

- 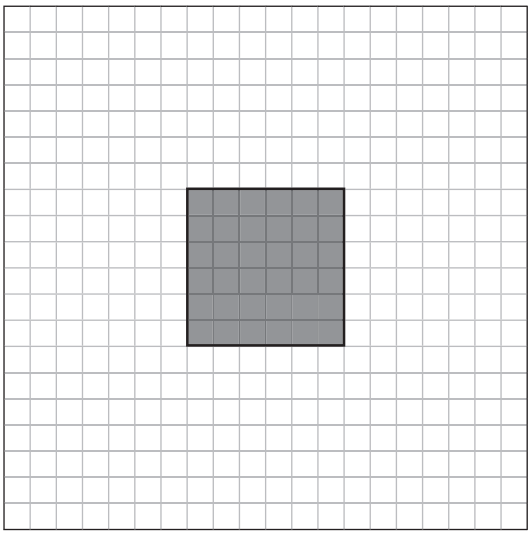

**Score Points:**

Apply 2-point holistic rubric.

Standard: 1.1.C Patterns, Functions, Algebra



© Colorado Department of Education
Page may be reproduced electronically.

**3**

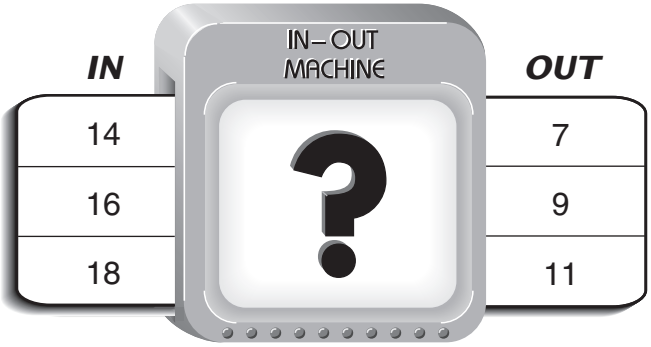

Study the ***In-Out*** machine shown below.

What is the rule that changes ***In*** numbers to ***Out*** numbers?

- ○ Divide the ***In*** number by 2.
- ○ Add 7 to the ***In*** number.
- ● Subtract 7 from the ***In*** number.
- ○ Subtract 6 from the ***In*** number.



© Colorado Department of Education
Page may be reproduced electronically.

**4** José counted the number of pretzels in 6 bags of Crunchy Pretzels. The table below shows his results.

CRUNCHY PRETZELS

| Bag | Number of Pretzels |
|---|---|
| 1 | 97 |
| 2 | 99 |
| 3 | 102 |
| 4 | 96 |
| 5 | 100 |
| 6 | 97 |

What is the range of pretzels found in the bags?

- ○ 3
- ○ 4
- ○ 5
- ● 6

pretzel—a salty bread

© Colorado Department of Education
Page may be reproduced electronically.

**5** Alyssa is making a pattern by stretching rubber bands around nails on a board. All the triangles she makes have the same shape.

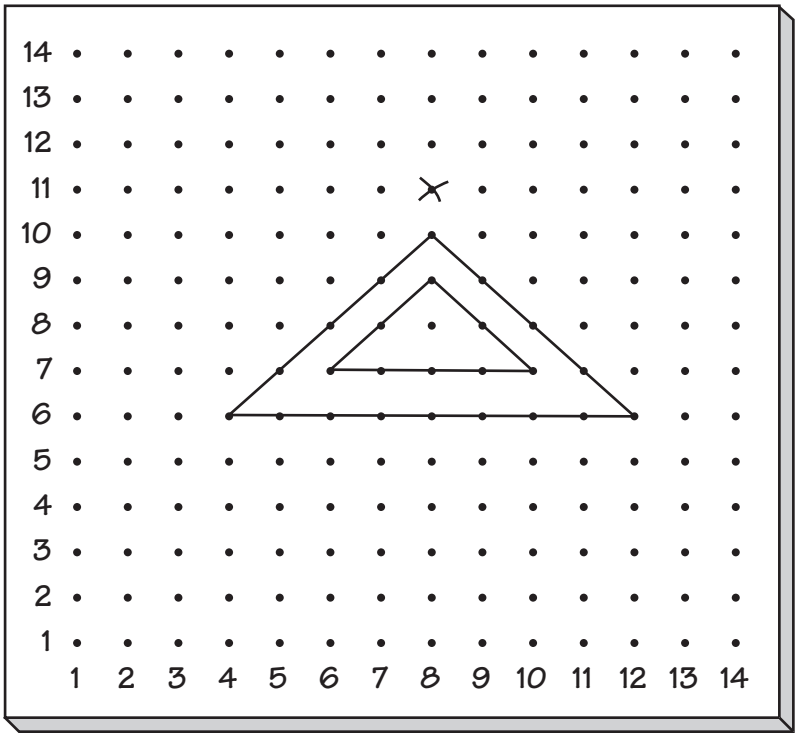

***Part A***

Alyssa is starting the next triangle at the nail marked with an **X** at the ordered pair (8, 11).

In the space below, draw Alyssa's third triangle.

***Part B***

On the lines below, write the ordered pairs of the nails that will be the other two corners of the new triangle.

(_____, _____) and (_____, _____)



© Colorado Department of Education
Page may be reproduced electronically.

**Rubric**

**Exemplary Response:**

3 Points

***Part A***

- Student response shows a larger triangle with vertices at (2, 5), (14, 5), and (8, 11).

**AND**

***Part B***

- Student response indicates that (2, 5) and (14, 5) are the coordinates of the new triangle not given in the item.

**Score Points:**

Apply 3-point holistic rubric.

Standard: 4.4.C Geometric and Spatial Sense



© Colorado Department of Education
Page may be reproduced electronically.

**6**

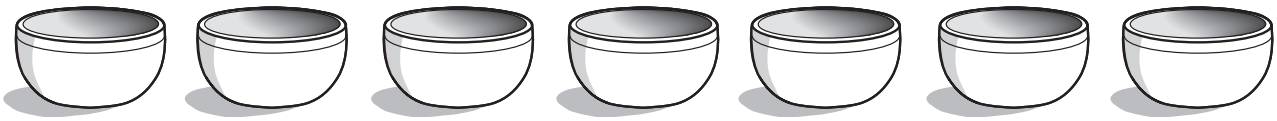

Carmen put 6 buttons into each bowl.

Choose the number sentence that can be used to find the total number of buttons.

○ $6 + 7 = \square$

● $7 \times 6 = \square$

○ $6 + 6 + 6 + 6 + 6 + 6 = \square$

○ $7 + 7 + 7 + 7 + 7 + 7 + 7 = \square$



© Colorado Department of Education
Page may be reproduced electronically.

**7**

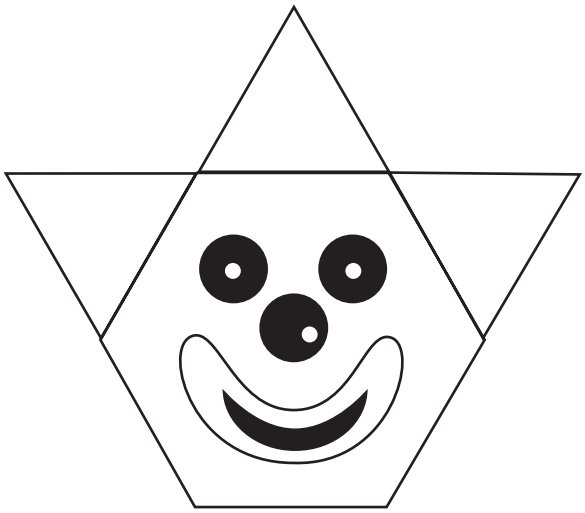

Kara used 1 yellow hexagon and 3 green triangles to make the clown shown below.

How many green triangles would she use to make 5 clowns?

- ○ 5
- ○ 8
- ○ 12
- ● 15

© Colorado Department of Education
Page may be reproduced electronically.

**8** Richard made a list of the ages of his cousins.

Which age is the mode on his list?

- ○ 5
- ● 9
- ○ 11
- ○ 12

**MY COUSINS**

| Name | Age |
|---|---|
| Joshua | 9 |
| Alan | 11 |
| Sophia | 11 |
| Sayo | 19 |
| Maria | 5 |
| Dennis | 8 |
| Francis | 9 |
| Vincent | 9 |



© Colorado Department of Education
Page may be reproduced electronically.

**9** Members of a 5th-grade class voted on their favorite outdoor activities. The results of the vote are shown in the table below. Study the table.

FAVORITE OUTDOOR ACTIVITY

| Activity | Number of Votes |
|---|---|
| Baseball | 𝍸 𝍸 IIII |
| Bike riding | 𝍸 III |
| Basketball | 𝍸 𝍸 |
| Soccer | IIII |

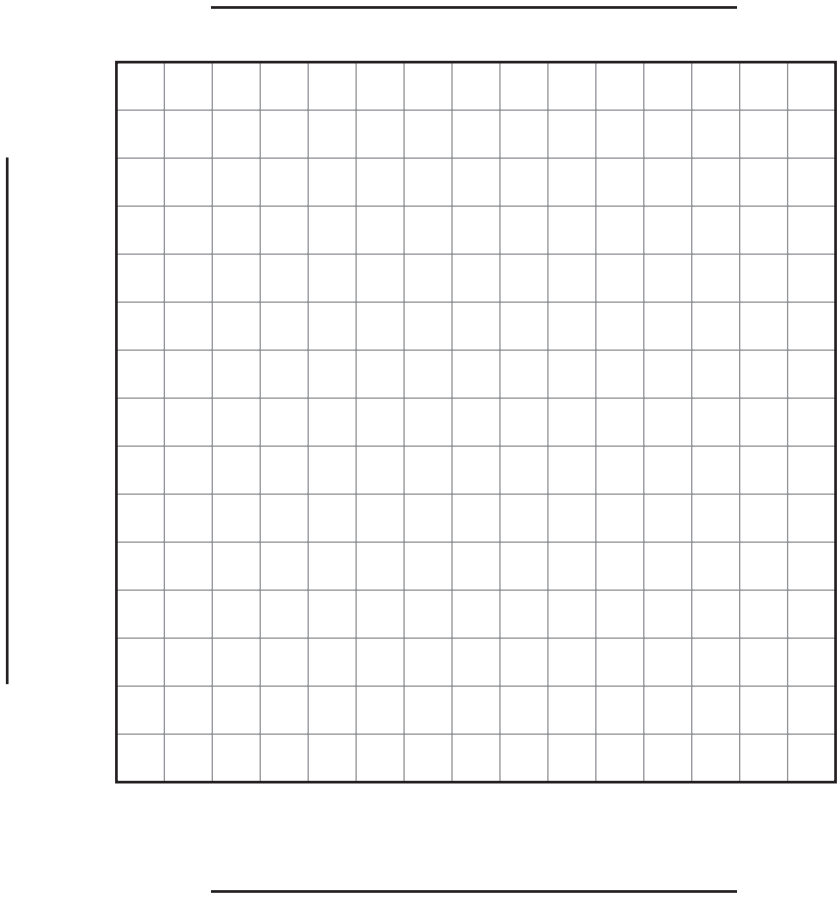

***Part A***

Use the grid on page 2 to make a **bar graph** that shows the results of the vote.

Be sure to

- title your bar graph
- label each axis
- use an appropriate scale

**Use grid on page 12**

grid—pattern of lines that form squares

© Colorado Department of Education
Page may be reproduced electronically.

*Part A, continued*

*Part B*

On the lines below, write a question that can be answered from the information in your graph.

_____

_____



© Colorado Department of Education
Page may be reproduced electronically.

**Rubric**

**Exemplary Response:**

4 Points

***Part A***

- 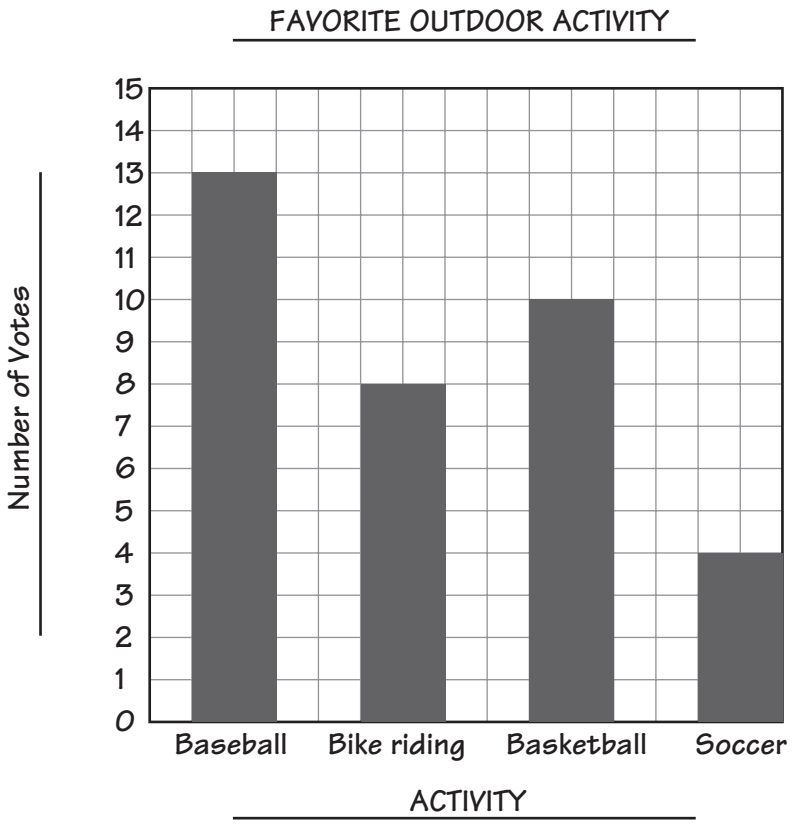


**AND**

*Part B*

- Student writes a question that can be answered only with information from the graph.

**Score Points:**

Apply 4-point holistic rubric.

Standard: 3.1.B Data Analysis, Probability, and Statistics

© Colorado Department of Education
Page may be reproduced electronically.

**10** Which of the following does **not** mean 48 ?

- ○ $10 \times 4$ and add 8
- ● $25 \times 2$ and subtract 8
- ○ 24 doubled
- ○ $12 + 12 + 12 + 12$



© Colorado Department of Education
Page may be reproduced electronically.

**11**

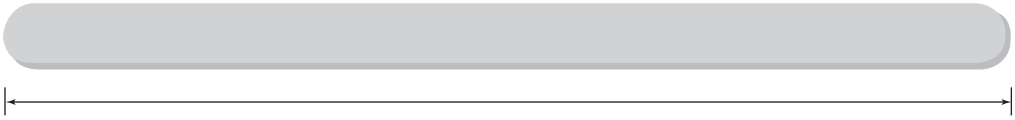

Use your punch-out ruler to help you solve this problem.

How long is this stick?

○ 5 centimeters

○ 6 centimeters

● $5\frac{1}{4}$ inches

○ $6\frac{1}{4}$ inches

© Colorado Department of Education
Page may be reproduced electronically.

**12**

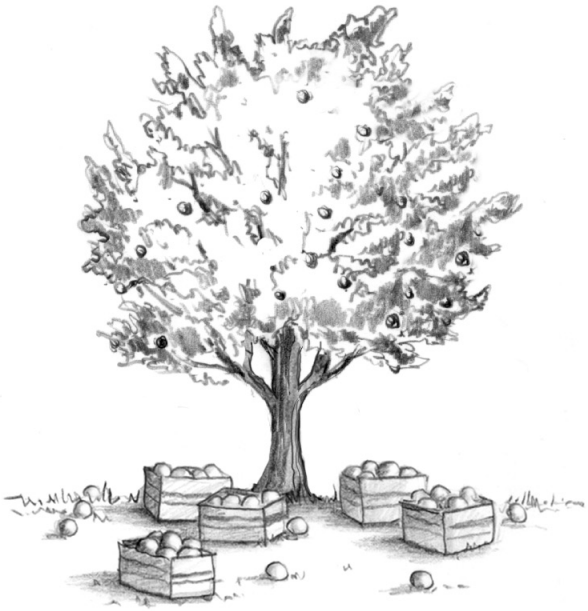

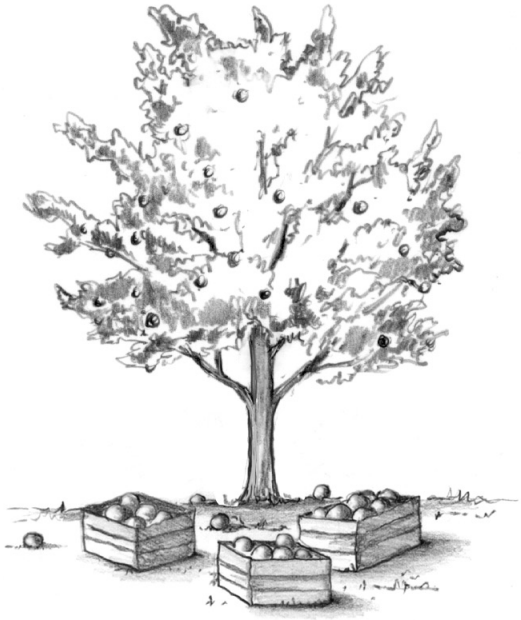

Francis and Jim picked peaches.

Francis filled 5 boxes and Jim filled 3. If each box holds 27 peaches, how many more peaches did Francis pick than Jim? In the space below, show your work and write your answer on the line.

_____ more peaches



© Colorado Department of Education
Page may be reproduced electronically.

**Rubric**

**Exemplary Response:**

2 Points

- Student response shows a complete and correct process and a correct answer of 54 more peaches.

**Score Points:**

Apply 2-point holistic rubric.

Standard: 6.2.C Operation and Calculation

© Colorado Department of Education
Page may be reproduced electronically.

**13**

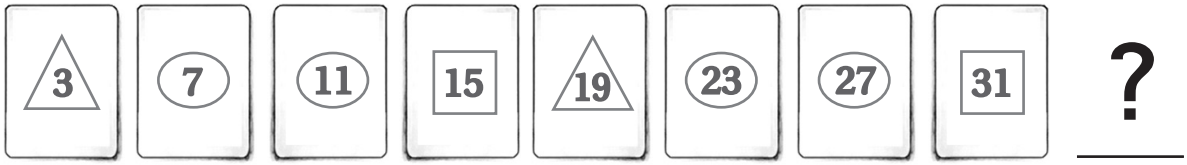

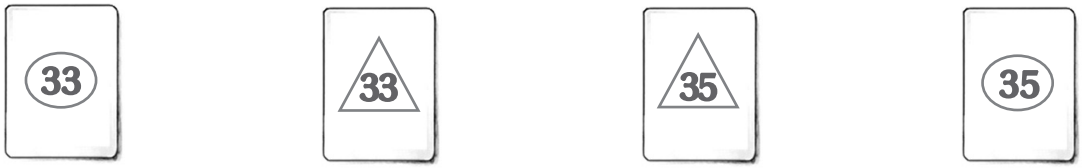

Look at the cards arranged in the pattern below. If the pattern continues, what will the next card be?

○ ○ ● ○

arranged—put in order according to a rule

continues—keeps on going



© Colorado Department of Education
Page may be reproduced electronically.

**14** 12.4 + 7.9 =

- ○ 19.3
- ○ 193
- ● 20.3
- ○ 203

© Colorado Department of Education
Page may be reproduced electronically.